Name _____

TEEN NUMBERS Ten Frames

Finish filling in the ten frames to match the teen number.

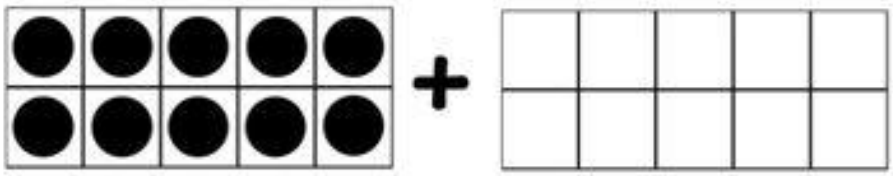

= 18

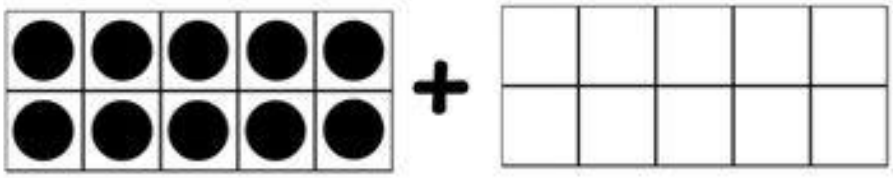

= 15

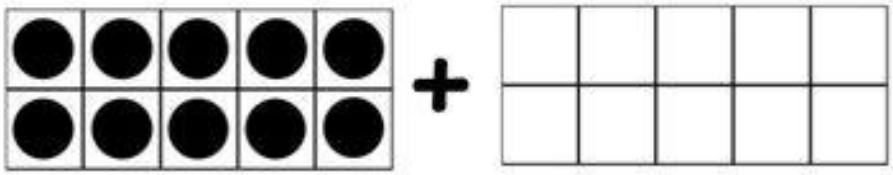

= 12

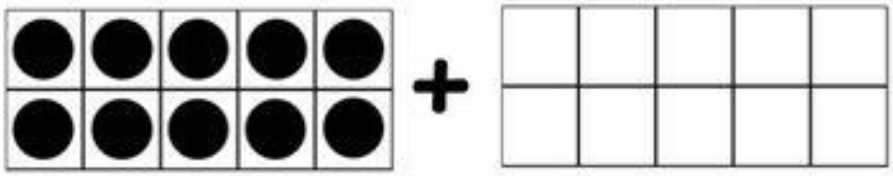

= 13

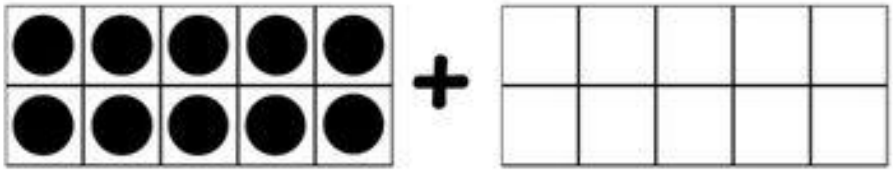

= 17

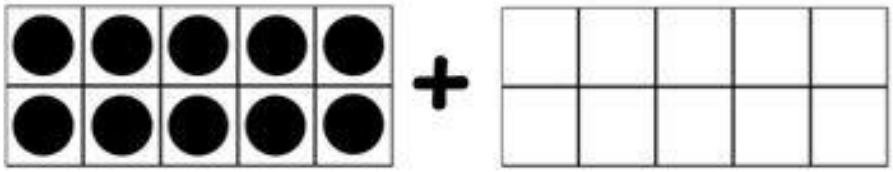

= 1

keeping my KIDDO & KINDERS BUSY

Teen Numbers Math Worksheet for 1st Grade from WorksheetHero.com